3 Times Table Maths Mastery Mat

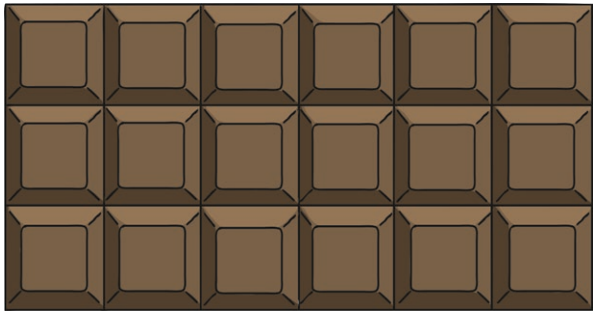

How many squares of chocolate are there?

squares

Explain the mistake in the statement below.

There are 3 equal groups with 4 in each group.

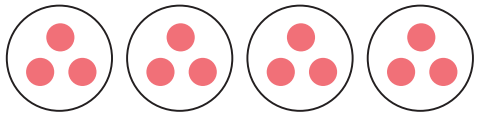

Complete the bar model.

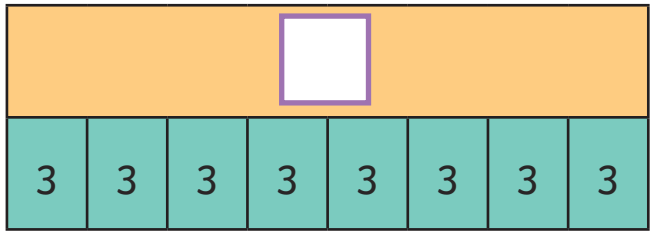

Complete these calculations.

$3 \times 9 = \square$

$0 \times 3 = \square$

$36 \div \square = 12$

$3 = \square \div 2$

Solve this problem.

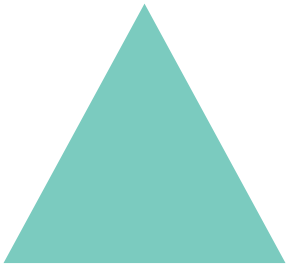

If one triangle has three vertices, how many vertices would 11 triangles have in total?

vertices

Circle the numbers that are **not** multiples of 3.

60 11 21

6 4

23 15

visit twinkl.com

3 Times Table Maths Mastery Mat

Complete these calculations.

3 × 3 = ☐

3 × 30 = ☐

☐ × 3 = 90

3 × ☐ = 900

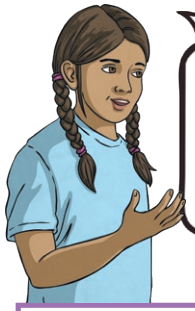

True or ***false***?

3 is an odd number so all multiples of 3 must be odd numbers.

Explain your answer.

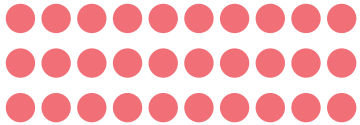

Circle the calculations that are represented by this array.

9 × 3 = 27

30 ÷ 3 = 10

3 × 10 = 30

9 = 27 ÷ 3

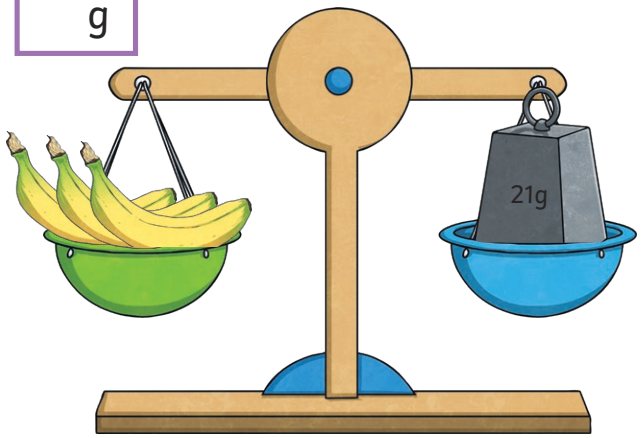

What is the mass of one banana?

☐ g

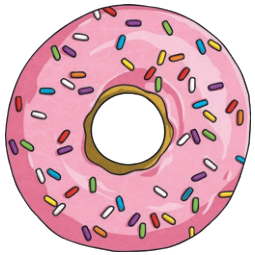

Solve this problem.

There are 3 donuts in a bag.

How many donuts are there in 5 bags?

☐ donuts

Guess the number.

My number is a 2-digit number.

It is multiple of 3 and a multiple of 4.

It has 6 ones.

The digit total is 9.

☐

visit twinkl.com